COLEGIO ALBORADA
ENGLISH DEPARTMENT
4º GRADERS

TELLING THE TIME!

1.

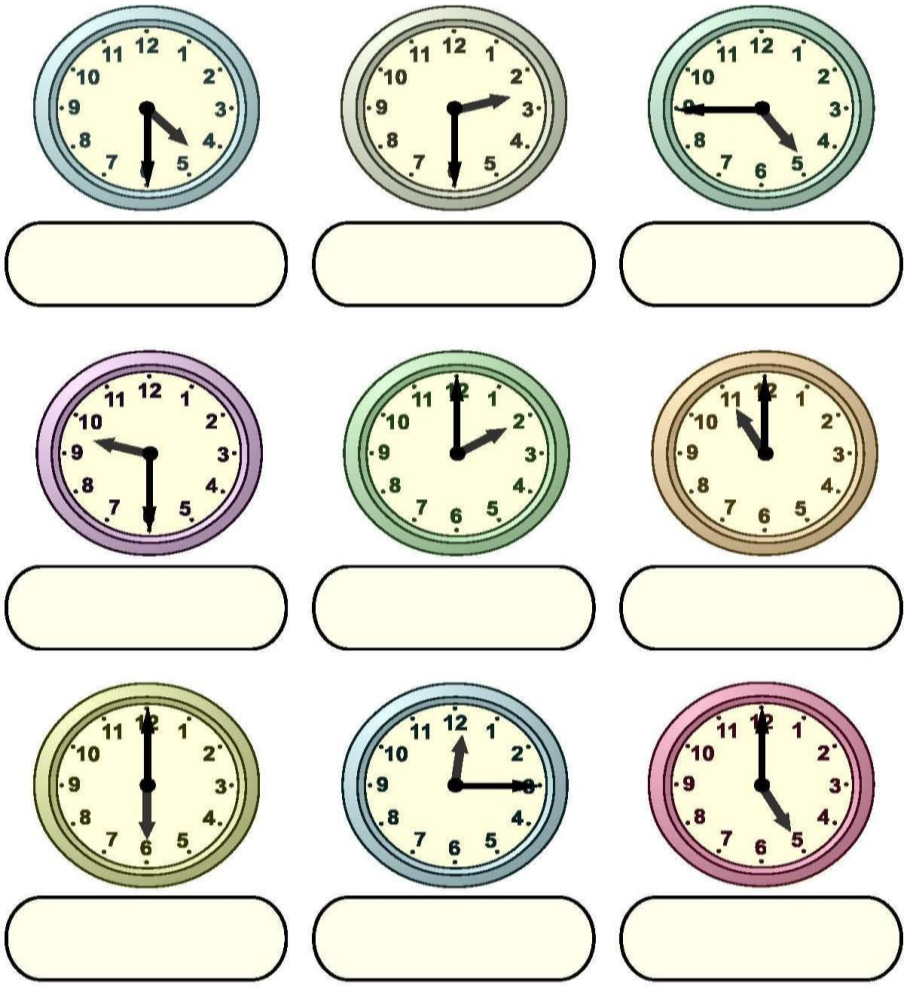

Look at the following clocks and write the time. You can use the power point presentation to help you.

COLEGIO ALBORADA
ENGLISH DEPARTMENT
4º GRADERS

Draw the hands on the clock.

It's half past two	It's eight o'clock	It's a quarter past seven	It's a quarter to five

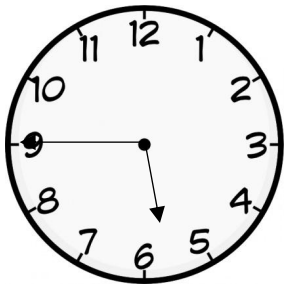

Colour the boxes to match the times.

Quarter past 10

5:45

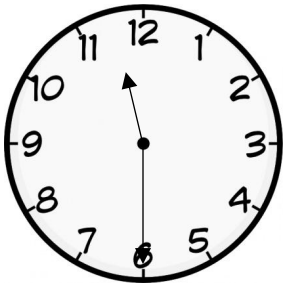

11:30

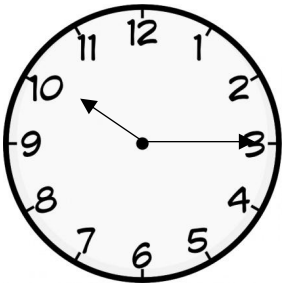

10:15

Half past 11

Quarter to 6

Write the time for each clock.

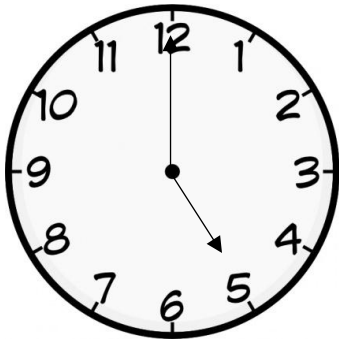	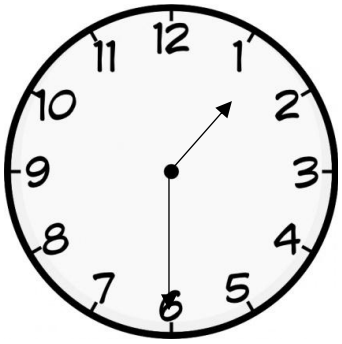	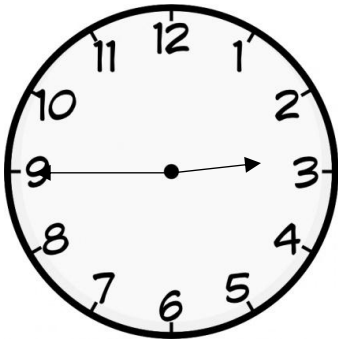	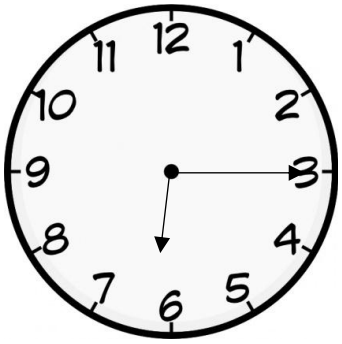
_____	_____	_____	_____

If you have any doubts, don't hesitate, just send us an email to consultainglesalborada@gmail.com we will answer your questions.